FRSD Distance Learning: 1st Grade - May 4 - May 8

Hello FRSD K-5 families! As we move forward with our new distance learning format, we hope to partner with you to make this transition as smooth as possible. We know that this is a stressful time for our students and we want to be sensitive to their (and your) needs. As such, at this time distance learning at the K-5 level is being rolled out slowly, with all of our families being considered.

A paper packet will be available via the links below, each Monday which will include a weekly lesson plan as well as work from both our ELA and Math curricula. Alternately, packets will be available for pickup on Mondays at the school. Teachers will be reaching out to you at least once weekly regarding the progress of your student in their classwork. Also available to families are the online supplemental resources linked to via the COVID-19 link on the FRSD webpage under "Supplemental Learning". Please reach out to your teacher with any questions, concerns, or feedback going forward. If the school closure is extended beyond the current timeline, we will reassess our plans as needed. Thank you for your continued partnership in your child's education!

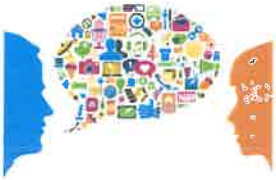

Contact Information:

1. Teachers will be available from 8:00-4:00 each day.

2. If you are unable to reach a teacher for some reason, leave a message or send an email and they will get back to you within 24 hrs.

3.

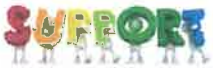

Please know that many of our teachers will be using Google Voice- this number may look unfamiliar when they call you

Differentiation/Extension/Supports:

1. We understand that you may need to provide your child with extra support or extension activities during this time.

2.

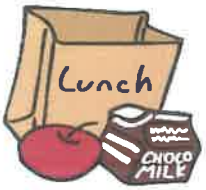

If you are unable to access the online Differentiation/Extension document online, please communicate with your child's teacher for more ideas

FRSD Meal Plan:

1. FRSD is providing free meals (sack lunch & breakfast) to **anyone** 18 years or younger at the following locations in our community:

2. VES Parking Lot: Drive through from 11:00-12:30

3. There are 13 bus routes for meal delivery with a few stops per route. The stops/routes are listed here.

4.

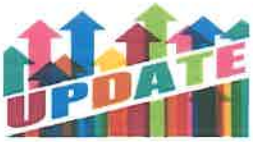

If you cannot make it to one of these locations and need meals delivered to your house please contact your school office by 8:00 AM of the day you need them delivered and let us know how many kids need a meal, your address and a phone number where you can be reached.

Stay Informed:

Please remember to check the Fern Ridge School District webpage for updates.
https://www.fernridge.k12.or.us/

Tristen Burns tburns@fernridge.k12.or.us 541-952-2374

Kasey Cutsforth kcutsforth@fernridge.k12.or.us 541-995-0804

Deanna Greene dgreene@fernridge.k12.or.us 541-991-6364

Rochelle Orme rorme@fernridge.k12.or.us 458-201-3136

Elizabeth Skenzick eskenzick@fernridge.k12.or.us 541-972-3950

WEEKLY MESSAGE from grade level teams: You're doing great! Thank you for all your time and energy in helping your 1st grader through the packet. This week follows the same format as last week. As always, we want to hear your questions and help any way we can! --Your 1st grade teaching team

Mon. 5/4	Tues. 5/5	Wed. 5/6	Thurs. 5/7	Fri. 5/8
Assignments	**Assignments**	**Assignments**	**Assignments**	**Assignments**
Writing: Weekend news - write about your weekend. What did you do (play board games, read a book, play outside, etc.)? Write 3 or more sentences with capitals, proper spacing, and end punctuation. Use page 2 in your packet. **Math:** OPTIONAL watch this lesson online at https://embarc.online/mod/page/view.php?id=22 Complete pages 3-4 in packet (problem set 17- topic: Add two-digit numbers using quick-tens) **Reading:** Using page 5 in packet, practice spelling words. 10 minutes of Reading a book of your choice. **PE:** 30 minutes of activity--your choice from the PE activity log.	**Writing:** Complete the directed drawing on page 6 by following the steps. Add details from the story. Write 3 or more sentences using the sentence starter provided. **Math:** OPTIONAL watch this lesson online at https://embarc.online/mod/page/view.php?id=24 Complete pages 7-8 in packet (problem set 19- topic: Add two-digit numbers) **Reading:** Using page 5 in the packet, practice high-frequency words (listed on pg. 1), like you did for spelling words. Read "The New Friend" starting on pg 164 of student book. **PE:** 30 minutes of activity--your choice from the PE activity log.	**Writing:** Choose one from the following 2 writing prompts... What did you learn about Makato? **OR** How would you make a new friend feel welcome? Write 3 or more sentences with capitals, proper spacing, and end punctuation. Use page 9 in packet. **Math:** Complete pages 10-11 (Mid-Module Review) in packet **Reading:** Complete mid-week review on pages 12-13 of packet. Re-read "The New Friend". Use the Classroom Conversation, on pg. 184, to guide discussion about story (you do not need to record answers, but feel free to add to your writing journal!) **PE:** 30 minutes of activity--your choice from the PE activity log.	**Writing:** Sunday is Mother's Day! Use the "All About _____" template on page 14 to write about someone special that takes care of you (ex. Mom, dad, grandma, grandpa, sibling, etc...) **(you do not need to return this page)** **Math:** OPTIONAL watch this lesson online at https://embarc.online/mod/page/view.php?id=25 Complete pages 15-16 in packet (problem set 20- topic: Coins and their value) **Reading:** Complete word work on pages 17-18 in packet. Re-read "The New Friend " **OR** read "Symbols of our Country" on page 186 of student book **PE:** 30 minutes of activity--your choice from the PE activity log.	**Writing:** Friday Free Write! Write 3 or more sentences of your choice with capitals, proper spacing, and end punctuation. Use journal page 19 in packet. **Math:** complete pages 20-21 in packet (review pages) **Reading:** Read and answer the comprehension questions on pg 22 of packet. **PE:** 30 minutes of activity--your choice from the PE activity log.

EXTRAS FOR THE WEEK (not required):

- Science lessons and videos at MysteryScience.com/school-closure-planning
- Daily exploration of fun topics at Scholastic.com/learnathome.
- IXL: Complete all "M" practice topics on Place Value. If finished with M, continue with "Q" practicing money. You can also practice social studies and science by logging into your IXL account.
- READ, READ, READ! Play and have fun!

~ week of 5/4- 5/8 ~
mon. pg. 1

This Week at a glance

Reading/Language Arts

LESSON 25

MAIN SELECTION

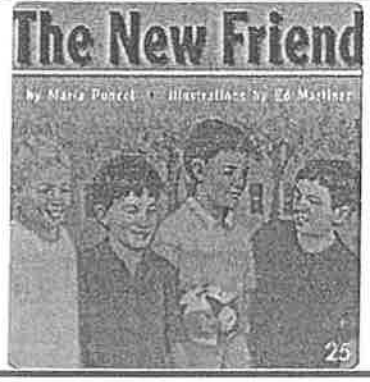

ESSENTIAL QUESTION

What can you learn from someone who is from another country?

COMPREHENSION

TARGET SKILL:
Understanding Characters
Narrator
TARGET STRATEGY:
Summarize

PHONICS

Vowel Combinations
ou, ow
oi, oy, au, aw

GRAMMAR

Contractions with *not*

FLUENCY

Phrasing:
Punctuation

SPELLING LIST

how
now
cow
owl
ouch
house
found
out
gown
town
* shout
* power

HIGH FREQUENCY WORDS

buy
city
family
myself
party
please
school
seven

WRITING

Narrative Writing:
Story
Focus Trait Conventions

ORAL VOCABULARY

blossom
ledge
lugging
shady
shallow
cavern

* BONUS WORDS :)

Name _____ Date _____

Monday Page 2

The	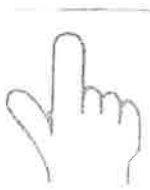	I sat on the mat.	c-a-t	.

Upper/Lower case | finger space | right words correct | sound out | punctuation

Name _____ Date _____

1. Solve using quick tens and ones drawings. Remember to line up your tens and ones and rewrite the number sentence vertically. 1 = tens ; o = ones
lines circles

a.

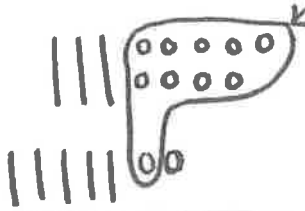

39 + 52 = 91 makes a ten

There are 9 tens and 1 ones = 91

b. 48 + 42 = _____

c. 47 + 42 = _____

d. 47 + 47 = _____

e. 68 + 17 = _____

f. 68 + 29 = _____

Do as many as you can! ☺

Name _____ Date _____

Core Addition Fluency Review: Missing Addends

1. 5 + ___ = 5
2. 4 + ___ = 5
3. 2 + ___ = 5
4. 3 + ___ = 5
5. 0 + ___ = 5
6. 1 + ___ = 5
7. 1 + ___ = 6
8. 0 + ___ = 6
9. 6 + ___ = 6
10. 5 + ___ = 6
11. 3 + ___ = 6
12. 4 + ___ = 6
13. 2 + ___ = 6
14. 2 + ___ = 7
15. 5 + ___ = 7
16. 6 + ___ = 7
17. 1 + ___ = 7
18. 0 + ___ = 7
19. 7 + ___ = 7
20. 3 + ___ = 7
21. 4 + ___ = 7
22. 4 + ___ = 8
23. 5 + ___ = 8
24. 6 + ___ = 8
25. 2 + ___ = 8
26. 3 + ___ = 8
27. 0 + ___ = 8
28. 8 + ___ = 8
29. 7 + ___ = 8
30. 1 + ___ = 8
31. 9 + ___ = 9
32. 0 + ___ = 9
33. 1 + ___ = 9
34. 2 + ___ = 9
35. 7 + ___ = 9
36. 6 + ___ = 9
37. 5 + ___ = 9
38. 3 + ___ = 9
39. 4 + ___ = 9
40. 4 + ___ = 10
41. 5 + ___ = 10
42. 6 + ___ = 10
43. 3 + ___ = 10
44. 1 + ___ = 10
45. 2 + ___ = 10

Name _____

Spelling Words

words with ow, ou

1. how
2. now
3. cow
4. owl
5. ouch
6. house
7. found
8. out
9. gown
10. town

Journeys Common Core
1st grade Spelling and Vocabulary Activities

Lesson 25 – The New Friend
Spelling Activities

(Choose three in a row like 'tic–tac–toe')

Pyramid Words b ba bat	Write each word two times using your opposite hand	Have a family member print out a word search with this week's spelling words: puzzlemaker.discoveryeducation.com/WordSearchSetupForm.asp
Divide each word into syllables like this cran ber/ry then sort the words by number of syllables	Write the spelling words and find at least two small words in each word	Write your word twice, once in regular letters and once in squiggly letters
Write your words in reverse ABC order	Make 'Choo–Choo Train Words'. Write each word end to end with no spaces. Use a different color for each word.	Write the definition of each word

© Teacher Tools and Time Savers 2013

Name: _____

Lesson 25

The New Friend, written by Maria Puncel. Illustrated by Ed Martinez.

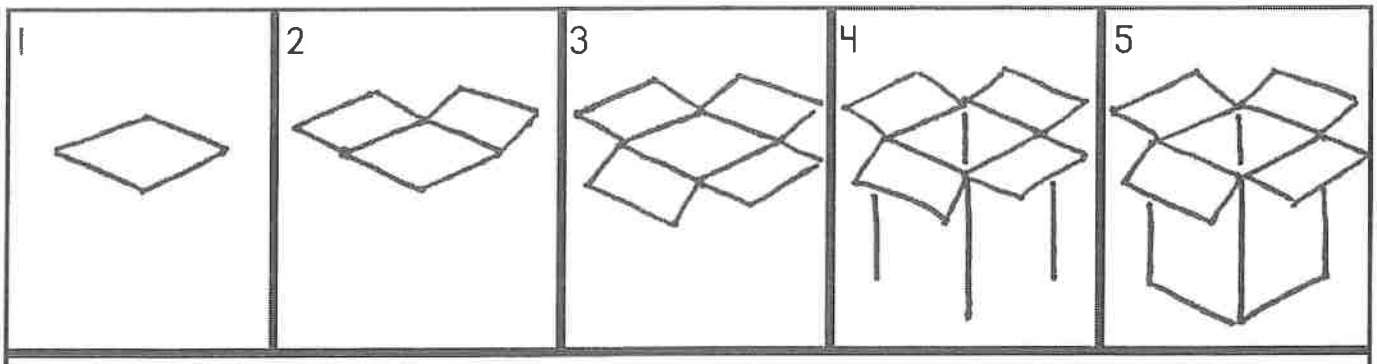

Help Makoto unpack a box! Draw to show some of the things he brought from Japan.

Makoto's new friends help him by

©Mrs. Skenzick's Classroom

Name _____ Date _____

Use the strategy you prefer to solve the problems below.

1. Adding tens and ones:

43 + 21 = 64

40 3 20 1

① add tens 40 + 20 = 60

② add ones 3 + 1 = 4

③ add tens and ones together 60 + 4 = 64

2. Quick tens:

43 + 41 = 84

tens

1111 000 ← ones

1111 0

84

3.

62 + 38 = _____

4.

52 + 48 = _____

5. Tens and ones chart:

75 + 14 = 89

tens	ones
7	5
1	4
8 tens	9 ones

89

6.

75 + 16 = _____

Use the strategy you prefer to solve the problems below.

7. 29 + 54 = _____	8. 27 + 54 = _____
9. 38 + 23 = _____	10. 58 + 36 = _____
11. 49 + 19 = _____	12. 28 + 69 = _____

Name

Date

Wednesday Page 9

The	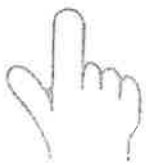	I sat on the mat.	c-a-t	.

capital/lower case finger space right space/correct word out punctuation

Wednesday Page 10

2. Fill in the missing numbers in the sequence.

a.

97, 98, _____, _____, _____, _____

b.

116, 117, _____, _____, _____

c.

_____, 14, _____, _____, 11, _____

d.

112, 111, ____, 109, ____, ____

3. Write the number as tens and ones in the place value chart, or use the place value chart to write the number.

a. 82

tens	ones

b. 99

tens	ones

c. _____

tens	ones
9	6

d. _____

tens	ones
10	5

4. Match the equal amounts.

a. 51 — 8 tens 6 ones

b. 68 — 8 ones 6 tens

c. 114 — 4 tens 11 ones

d. 86 — 11 tens 4 ones

Wednesday Page 11

5. Use <, =, or > to compare the pairs of numbers.

a. 69 ◯ 79

b. 15 ◯ 50

c. 99 ◯ 101

d. 110 ◯ 108

e. 61 ◯ 5 tens 11 ones

6. Ben thinks 92 ones is greater than 9 tens 2 ones. Is he correct? Explain your thinking using words, pictures, or numbers. Draw and write about tens and ones to explain your thinking.

7. Find the mystery numbers. Explain how you know the answers.

a. 10 more than 90 is _____.

tens	ones
9	0

→

tens	ones

b. 10 less than 90 is _____.

tens	ones
9	0

→

tens	ones

c. 1 more than 90 is _____.

tens	ones
9	0

→

tens	ones

d. 1 less than 90 is _____.

tens	ones
9	0

→

tens	ones

Wednesday Pg. 12

Name _____ Word Work Homework

Spelling: Word Bank	High Frequency Words:
how ouch gown now house town	family city buy please
cow found shout owl out power	party myself seven school

Write the spelling words three times each

1.
2.
3.
4.
5.
6.
7.
8.
9.
10.
11.
12.

Sort the spelling words

Words with "ou":

_____ _____ _____

_____ _____

Words with "ow":

_____ _____ _____

_____ _____ _____

_____

Put the High Frequency words in ABC order

A B C D E F G H I J K L M N O P Q R S T U V W X Y Z

1. _____ 5. _____

2. _____ 6. _____

3. _____ 7. _____

4. _____ 8. _____

Wednesday Pg. 12

Lesson 25, The New Friend

Dictation Sentences – Write each sentence two times

1. We saw an owl at school.
2. The family was in the house.

Do your sentences have:

- ☐ Finger spaces between words
- ☐ Capital at the beginning
- ☐ Punctuation
- ☐ Words spelled correctly

1.

2.

All About _____

_____ is____ years old

_____ likes to _____

_____

____ favorite food is_____

The best thing____ cooks is_____

____ favorite thing to do to relax

is_____

We like to _____ together

_____ is really good at_____

____ is really special to me

because_____

Here is a picture of me and _____

Name _____ Date _____

1.

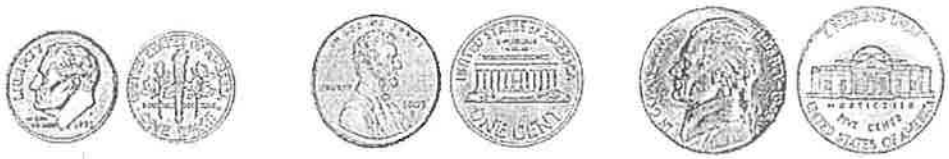

Use the word bank to label the coin. The front and back of the coin is shown.

penny
nickel
dime

a. _____ b. _____ c. _____

2. Draw more pennies to show the value of each coin.

a.

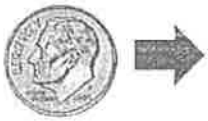

1

b.

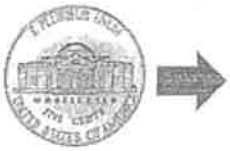

1

3.

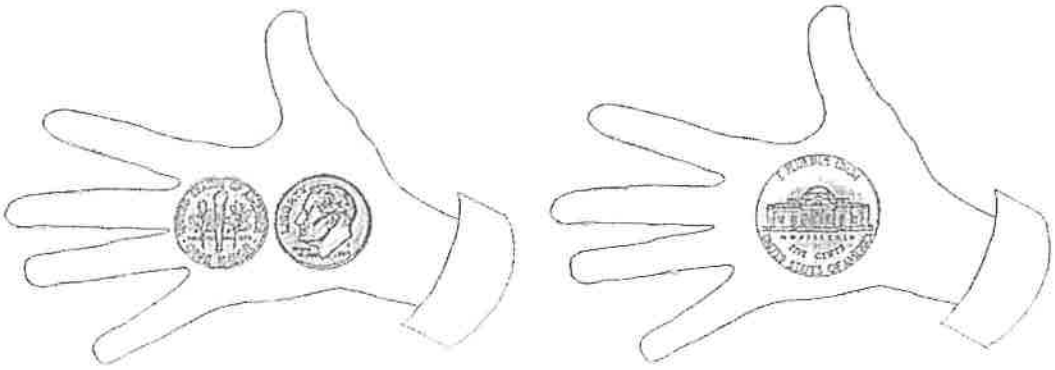

Kim has 5 cents in her hand. Cross off (x) the hand that cannot be Kim's.

4.

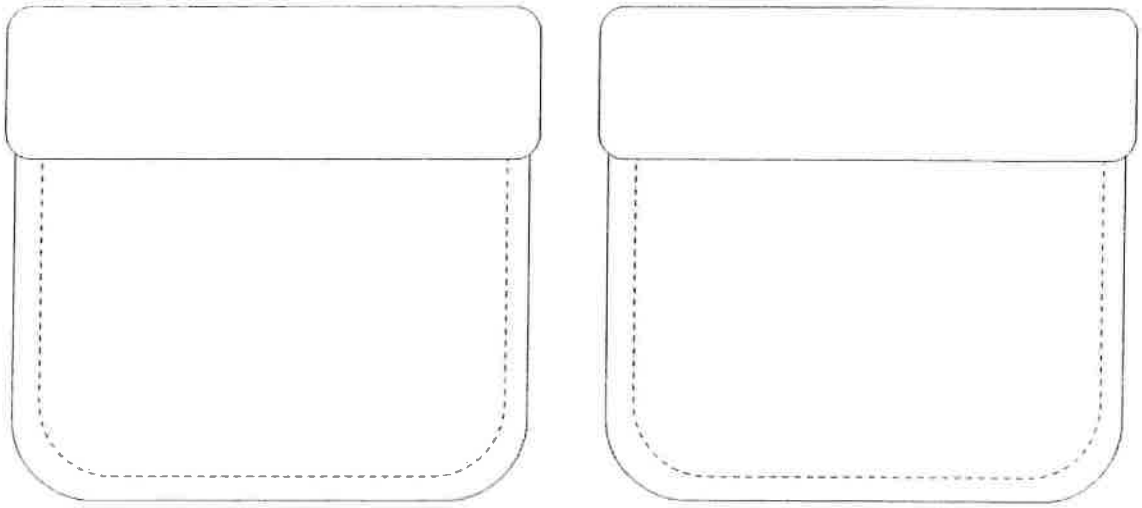

Anton has 10 cents in his pocket. One of his coins is a nickel. Draw coins to show two different ways he could have ten cents with the coins he has in his pocket.

5. Emi says she has more money than Kiana. Is she correct? Why or why not?

Emi's Money

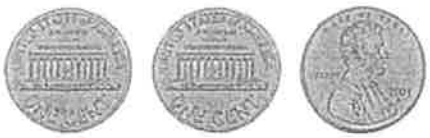

Kiana's Money

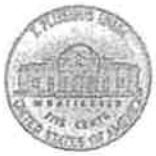

Emi is correct/not correct because _____

_____

©2013 Great Minds. eureka-math.org

Thursday Page 17

Name _____

Lesson 25
LEVELED PRACTICE A25.1

The New Friend
High-Frequency Words

Words to Know

Complete each sentence with a word from the box.

Words to Know

city	party	school
family	please	seven

1. Max will soon be _____ years old.
2. Tran is a new student at my _____.
3. We live in a big _____.
4. Always say _____ when you ask for something.
5. My mom is part of my _____.
6. I am going to Ana's _____.

Thursday Page 18

Name _____

The New Friend
Phonics: Words with *ou*, *ow*

Words with *ou*, *ow*

Write a sentence using each word.

Word Bank

howl house trout cowboy

1. _____

2. _____

3. _____

4. _____

Name _____ Date _____

Friday Page 19

The	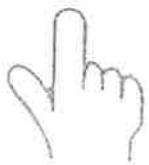	I sat on the mat.	c-a-t	.

Upper/lower case finger space sight words correct sound out punctuation

Name: _____

NBT

~~Friday~~

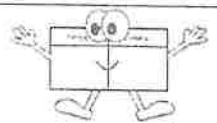

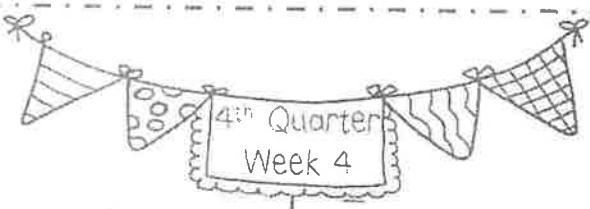

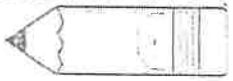

OA

~~Tuesday~~

Draw 10 more or cross out 10 less. Then write an addition or subtraction sentence.

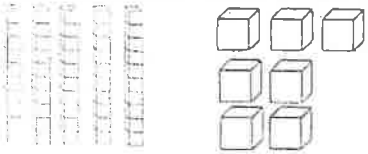

Jonah went to the beach. He saw 57 seashells. He gave 10 seashells to his brother. How many seashells does Jonah have left?

57 O ____ O ____

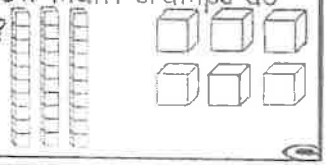

Jennifer and her friend are collecting stamps. Jennifer has 36 stamps. Her friend has 20 stamps. How many stamps do Jennifer and her friend have altogether?

36 O ____ O ____

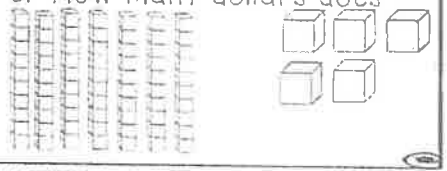

Gus has 75 dollars saved in his piggy bank. His baby brother broke the bank and lost 30 dollars. How many dollars does Gus still have in his piggy bank?

75 O ____ O ____

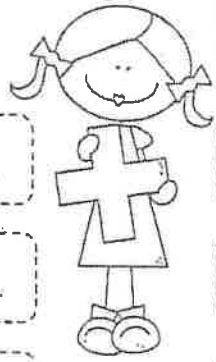

Circle the doubles (two numbers that are the same) and find their sum. Then, add 1.

1 + 6 + 6 = _____

1 + 12 = 13

5 + 5 + 1 = _____

2 + 1 + 2 = _____

4 + 1 + 4 = _____

9 + 1 + 9 = _____

10 + 1 + 10 = _____

7 + 7 + 1 = _____

0 + 1 + 0 = _____

1 + 1 + 1 = _____

6 + 6 + 1 = _____

3 + 3 + 1 = _____

8 + 1 + 8 = _____

~~Wednesday~~

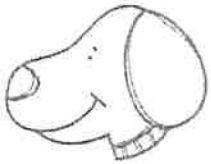

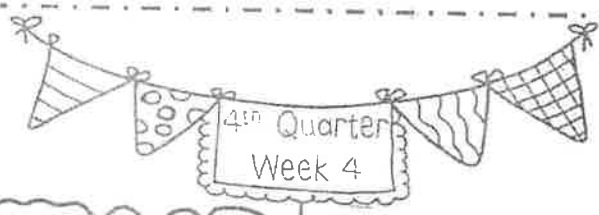

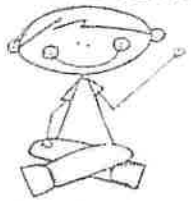

~~Thursday~~

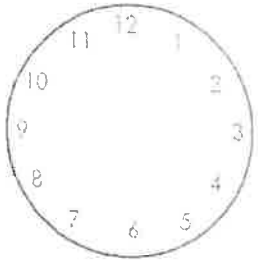

Isabel is going to play volleyball with her friends at 3:30pm. Draw the hands on the clock to show at what time she goes to play volleyball.

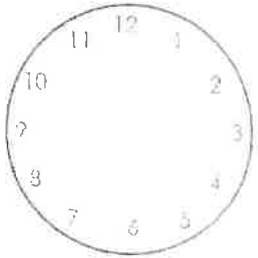

Sadie, the dog, loves to go on walks. Her mom walks her at 1 o'clock every day. Draw the hands on the clock to show at what time Sadie will go on a walk.

1.

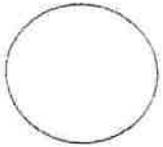

Dave cut his pizza into fourths. Draw lines in Dave's pizza to show how he cut it.

2.

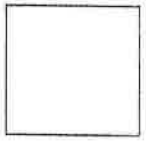

Ashley wants to share her brownie with one friend. Draw a line to show how Ashley should cut her brownie so that she and her friend each have an equal share.

3.

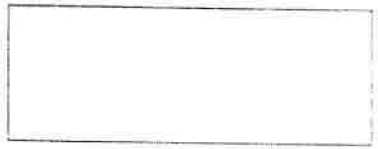

Janice and her 3 friends are going to share a cake. Draw lines in the cake to show how Janice and her friends should cut their cake so that they each have an equal share.

Name: _____

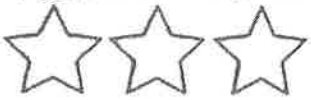

I can Read it 3 times!

-OW

Phonics Reading Comprehension

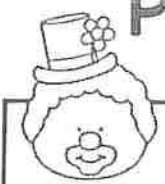

Directions: Read the passage and answer the questions.

The Circus

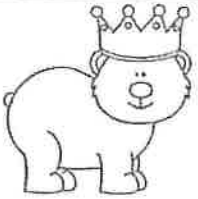

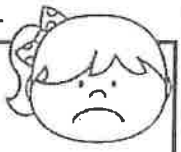

The whole town is at the circus. What a crowd!

First come the clowns. The crowd howls with laughter.

Now comes a brown bear. He has a little crown. The bear prowls back and forth. The crowd frowns. The bear growls at the crowd. The crowd scowls.

Last, the acrobats hang down. The crowd's frowns turn upside down. The show ends and the clowns, brown bear, and acrobats take a bow.

1. Who goes to the circus? red

2. What comes first at the circus? orange

3. Who takes a bow at the end of the show? green

Physical Education ACTIVITY LOG

Kindergarten - 5th Grade

Use this activity log to track your physical activity minutes for 1 week. Have an adult put their initials next to each day that you complete 30 - 60 minutes. Do the warm-up, pick a fitness activity from the list, and do the cool down. (An example day is done for you).

Day	Warm-up	Fitness Activity	Cool Down	Total
Example Day	*Warm-up 5 Minutes*	*Family Hike 25 Minutes*	*Cool Down 5 Minutes*	*35 Minutes*
Monday				
Tuesday				
Wednesday				
Thursday				
Friday				

Warm-up Routine

1. Jog around the house once or down the hall 5 times.
2. Lunges around the house or down the hall 2 times
3. Jumping jacks in place 15 times.
4. Standing squats 10 times.

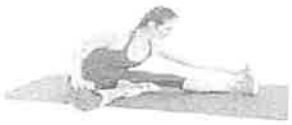

Cool Down Routine

1. Stand feet shoulder width apart. Bend the right leg and lean to the right. This works the inside of your leg. (10 seconds) Switch legs and bend the left leg and lean to the right. (10 seconds)
2. Look at the stretch picture. Sit down legs straight, bend the right leg so the bottom of the foot is facing and touching the inside inner thigh. Lean forward and touch your left foot slowly for 10 seconds, Switch legs and have the left leg bent and touching the right foot slowly for 10 seconds.
3. Arm circles on the side 10 times and reverse arm circles 10 times

Fitness Activity Choices

Family Walk
Jog Around The House
Badminton
Family Hike
HIIT Workout (YouTube)
Cosmic Kids Yoga (YouTube)
Jump Rope
Cup Stacking
Bike Ride/ Scooter Ride
Beach Body for Kids(online)
Fit Boost Activity (online)
Hopscotch
Relay races

Tag Game
Basketball Game
Frisbee
Yard Work
Walk The Dog
Soccer
Zumba Kids (online)
Build an Obstacle Course
Outdoor Scavenger Hunt
Playworks at Home(online)
Four Square
Chalk Obstacle Course on the sidewalk
Balloon Volleyball

Dance Party
Croquet
Play Catch
Stack Wood
Go Noodle (online)
Wiffle Ball
Jogging
Build a Fort
Juggling
Bean Bag Toss Game
Wall Ball
Hackysack